«Кто зимует, кто улетает?»

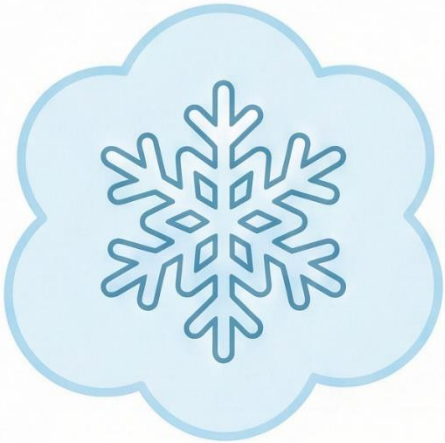

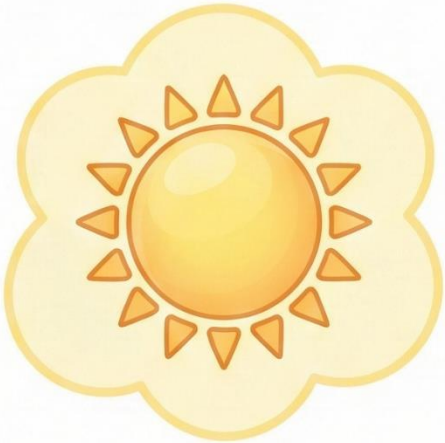

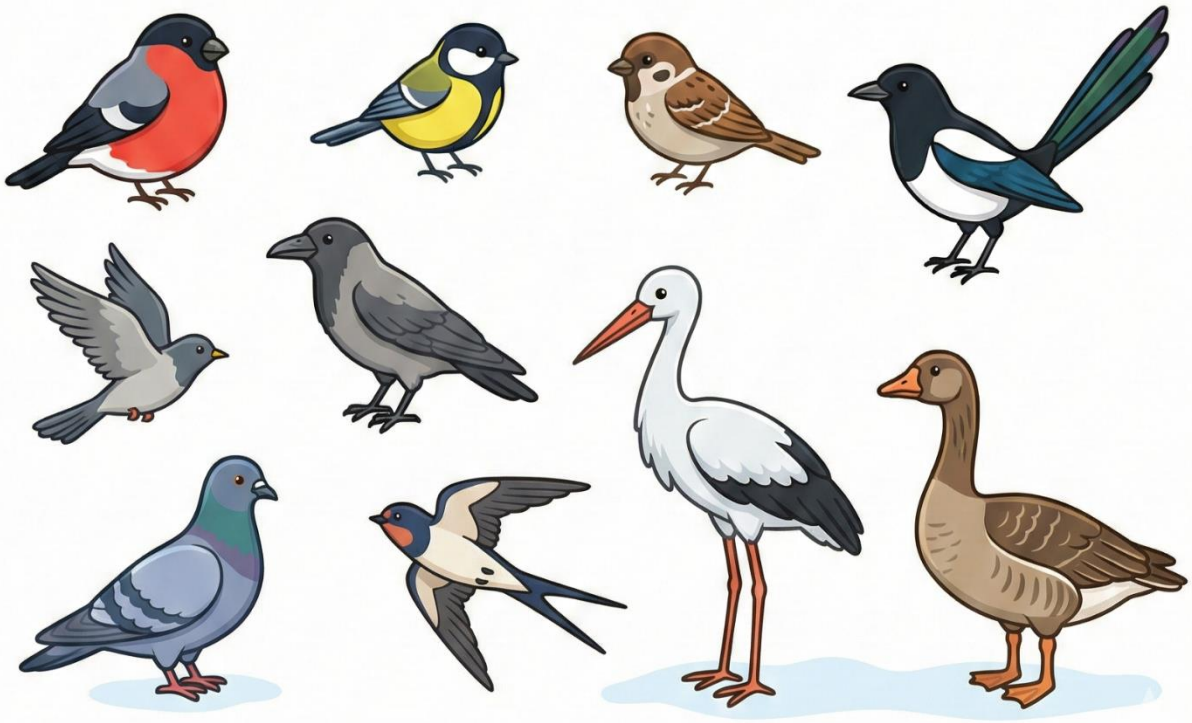

«Кому какая еда?»

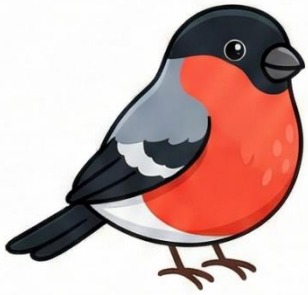

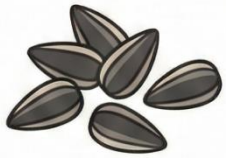

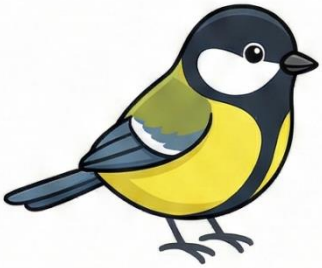

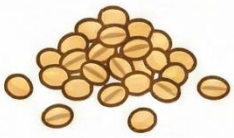

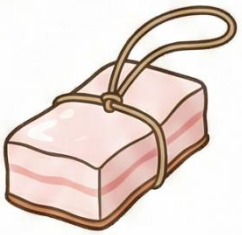

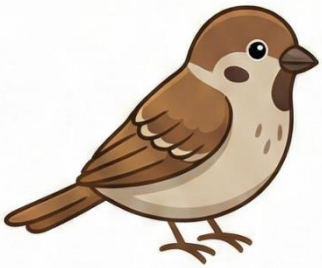

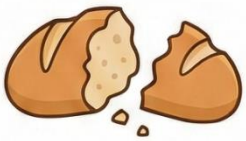

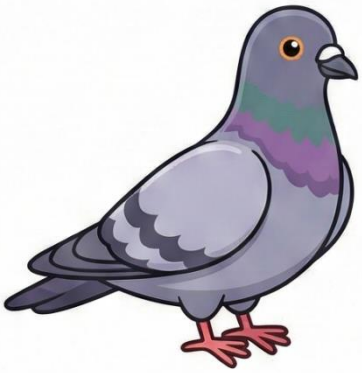

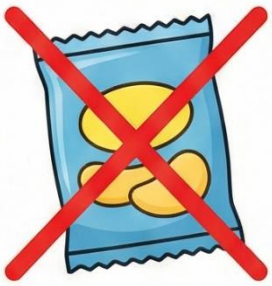

«Сколько птиц прилетело к кормушке?»

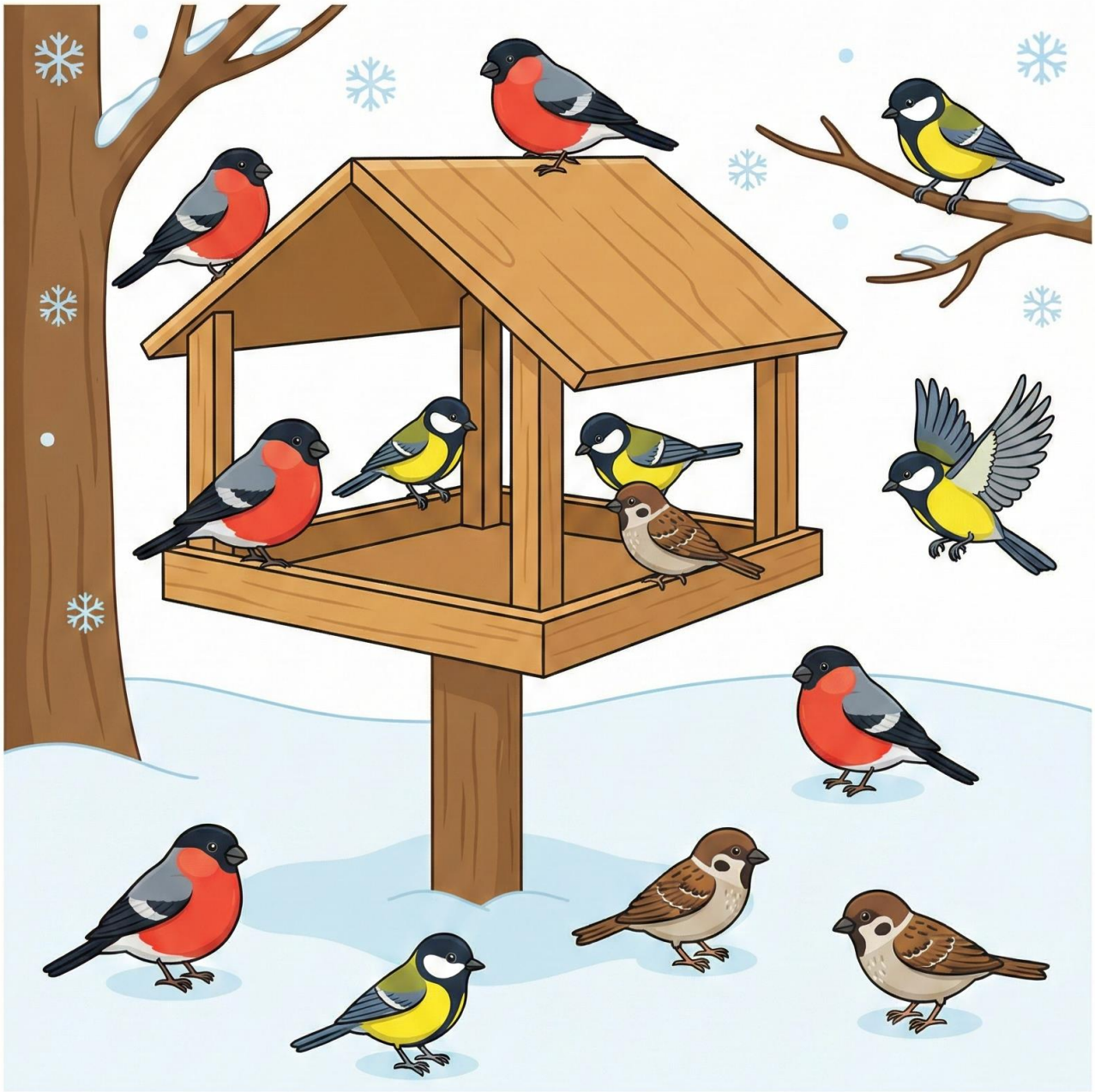

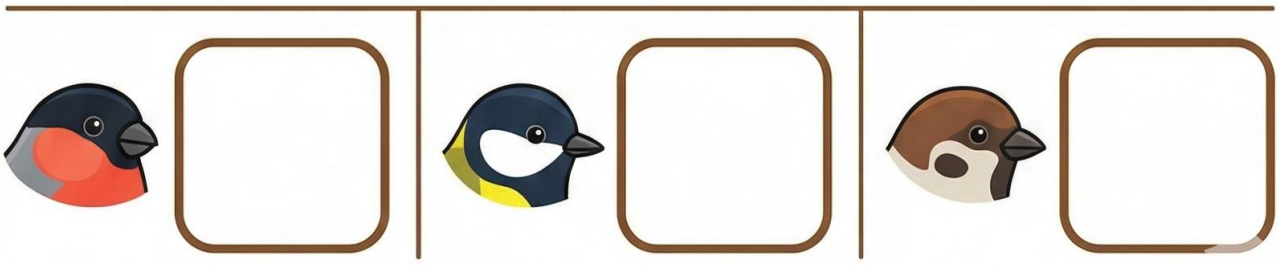

«Птичья математика»

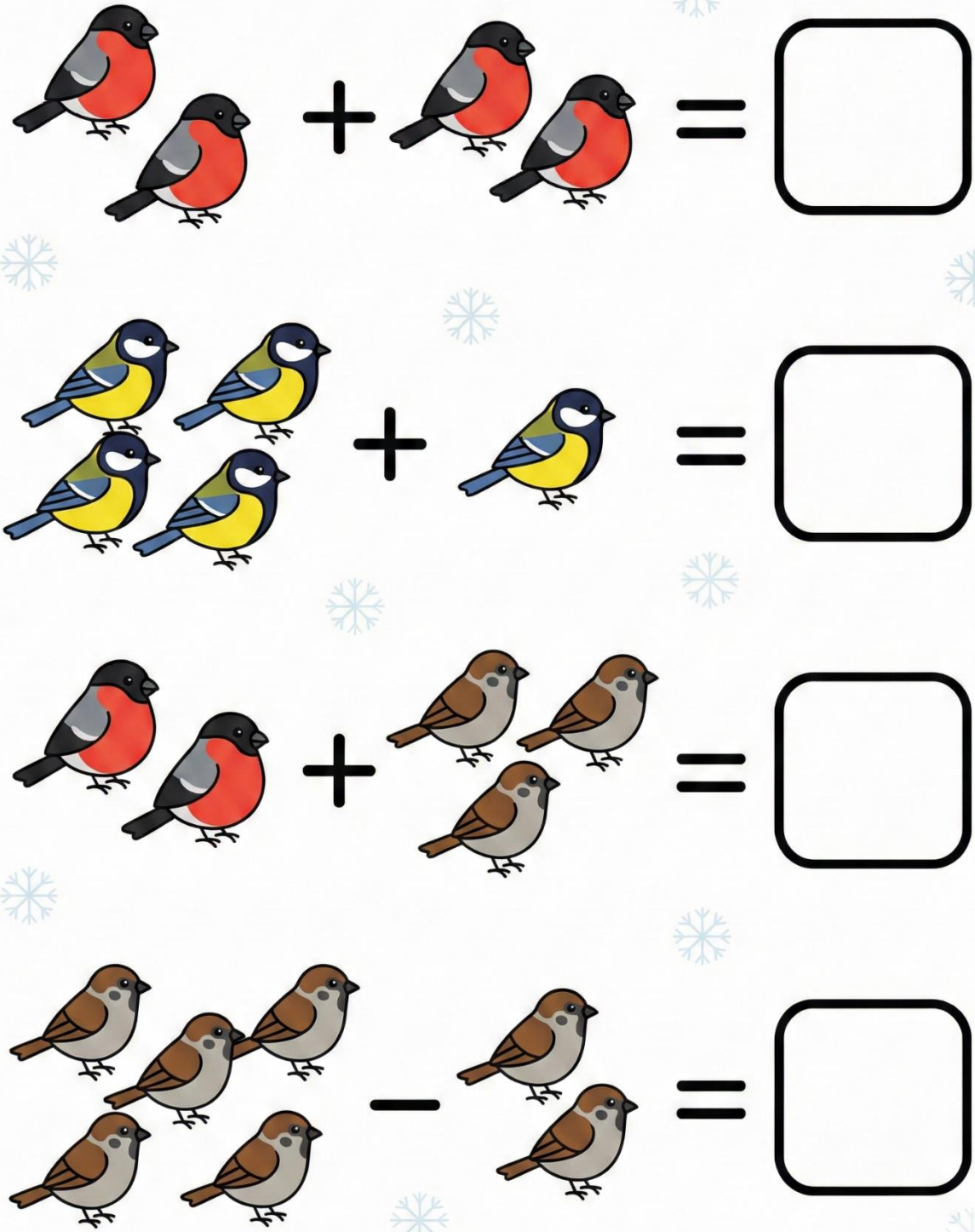